Subtraction Words

How Many More

How Much Less

How Many remaining

How Many are empty

Give AWay

Difference

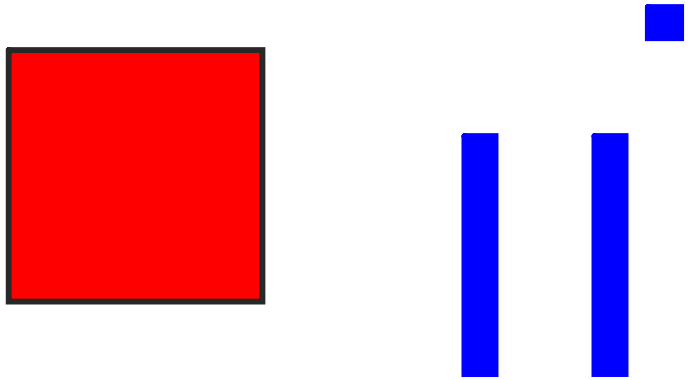

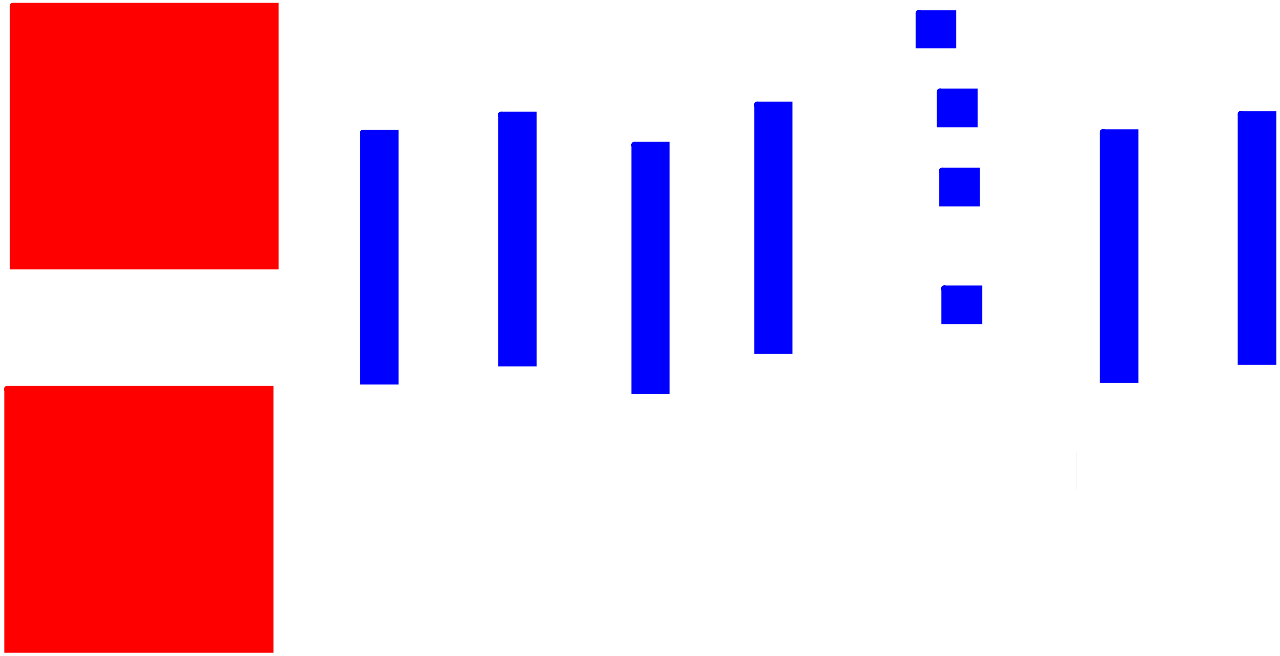

If you have this many base ten blocks and you give away 15, how many would you have remaining?

Which of the following equations would show what would happen if you gave away 185 blocks?

A) 264 - 185

B) 264 + 185

C) 185 - 264

D) 264 x 185

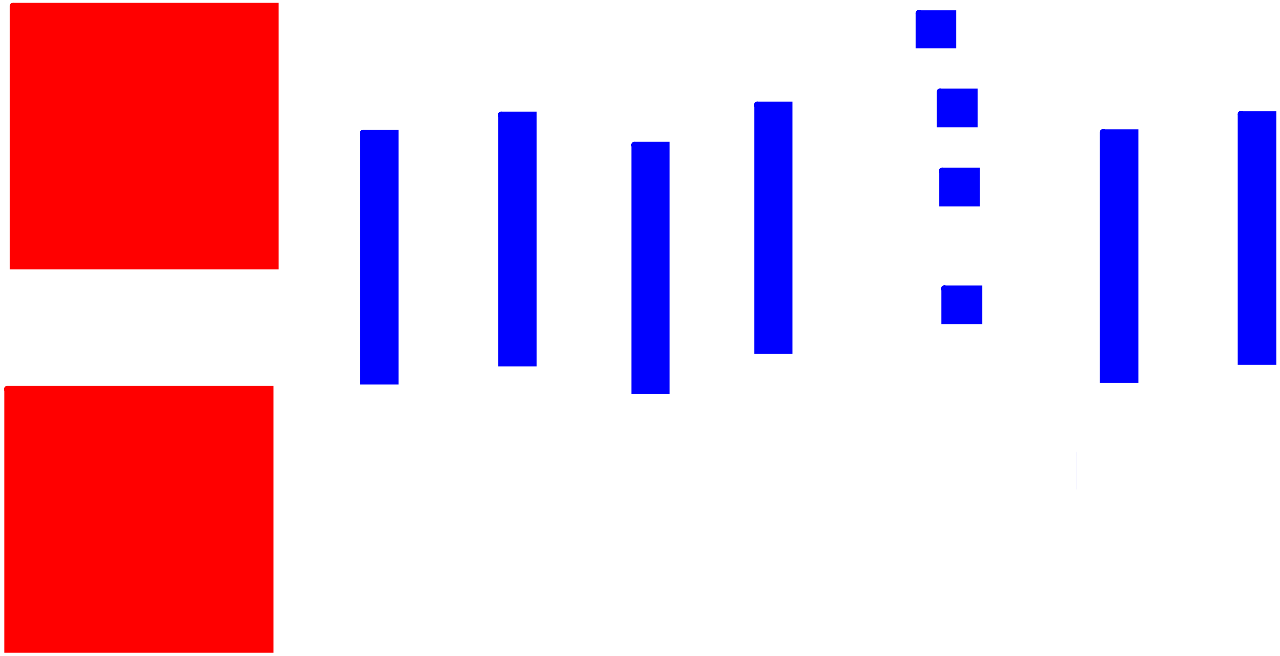

If 185 blocks were given away, how many blocks would remain?

Which of the following is another way of writing the number, eighty-five?

A) 237 - 152

B) 430 - 128

Calculate the difference

$$\begin{array}{r} 358 \\ 169 \\ \hline \end{array}$$